TEKNIK DIGITAL

GERBANG LOGIKA

Pengampu:
Fatchul Arifin
fatchul@uny.ac.id

Sumber acuan: Digital Systems: Principles and Applications, 11/e
Ronald J. Tocci, Neal S. Widmer, Gregory L. Moss

Copyright © 2011, 2007, 2004, 2001, 1998 by Pearson Education, Inc.
Upper Saddle River, New Jersey 07458 • All rights reserved

Mencakup:

- Gerbang logika dasar dan Table kebenaran AND, OR, NOT, NAND dan NOR.
- Ekspresi Boolean untuk gerbang logika.
- Teorema DeMorgan.
- Universal gerbang **NAND** dan **NOR**
- Concepts active-LOW dan active-HIGH

Copyright © 2011, 2007, 2004, 2001, 1998 by Pearson Education, Inc.
Upper Saddle River, New Jersey 07458 • All rights reserved

Konstanta Boolean

- Boolean algebra allows only two values—0 and 1.
  - **Logic 0** can be: *false, off, low, no, open switch*.
  - **Logic 1** can be: *true, on, high, yes, closed switch*.

Logic 0	Logic 1
False	True
Off	On
LOW	HIGH
No	Yes
Open switch	Closed switch

- The three basic logic operations:
  - **OR**, **AND**, and **NOT**.

Copyright © 2011, 2007, 2004, 2001, 1998 by Pearson Education, Inc.
Upper Saddle River, New Jersey 07458 • All rights reserved

Truth Tables

- A truth table describes the relationship between the input and output of a logic circuit.
- The number of entries corresponds to the number of inputs.
  - A 2-input table would have $2^2 = 4$ entries.
  - A 3-input table would have $2^3 = 8$ entries.

Copyright © 2011, 2007, 2004, 2001, 1998 by Pearson Education, Inc.
Upper Saddle River, New Jersey 07458 • All rights reserved

Examples of truth tables with 2, 3, and 4 inputs.

Output

Inputs

A	B	x
0	0	1
0	1	0
1	0	1
1	1	0

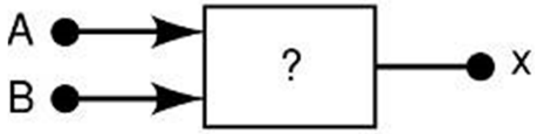

(a)

A	B	C	x
0	0	0	0
0	0	1	1
0	1	0	1
0	1	1	0
1	0	0	0
1	0	1	0
1	1	0	0
1	1	1	1

(b)

A	B	C	D	x
0	0	0	0	0
0	0	0	1	0
0	0	1	0	0
0	0	1	1	1
0	1	0	0	1
0	1	0	1	0
0	1	1	0	0
0	1	1	1	1
1	0	0	0	0
1	0	0	1	0
1	0	1	0	0
1	0	1	1	1
1	1	0	0	0
1	1	0	1	0
1	1	1	0	0
1	1	1	1	1

(c)

Copyright © 2011, 2007, 2004, 2001, 1998 by Pearson Education, Inc.
Upper Saddle River, New Jersey 07458 • All rights reserved

OR Operation With OR Gates

- The Boolean expression for the **OR** operation is:

$$X = A + B$$ — Read as "***X*** equals ***A*** **OR** ***B***"

The **+** sign does *not* stand for ordinary addition—it stands for the **OR** operation

- The **OR** operation is similar to addition, but when A = 1 and B = 1, the **OR** operation produces:

$$1 + 1 = 1 \textit{ not } 1 + 1 = 2$$

In the Boolean expression **x = 1 + 1 + 1 = 1**…

x is true (1) when A is true (1) ***OR*** *B is true (1)* ***OR*** *C is true (1)*

Copyright © 2011, 2007, 2004, 2001, 1998 by Pearson Education, Inc.
Upper Saddle River, New Jersey 07458 • All rights reserved

OR Operation With OR Gates

- An **OR gate** is a circuit with two or more inputs, whose output is equal to the **OR** combination of the inputs.

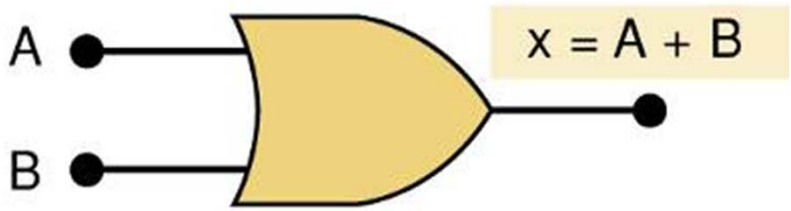

Truth table/circuit symbol for a two input OR gate.

OR

A	B	x = A + B
0	0	0
0	1	1
1	0	1
1	1	1

OR Gate

Copyright © 2011, 2007, 2004, 2001, 1998 by Pearson Education, Inc.
Upper Saddle River, New Jersey 07458 • All rights reserved

OR Operation With OR Gates

- An **OR gate** is a circuit with two or more inputs, whose output is equal to the **OR** combination of the inputs.

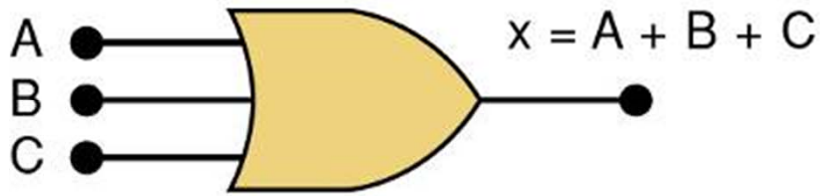

Truth table/circuit symbol for a three input OR gate.

A	B	C	x = A + B + C
0	0	0	0
0	0	1	1
0	1	0	1
0	1	1	1
1	0	0	1
1	0	1	1
1	1	0	1
1	1	1	1

Copyright © 2011, 2007, 2004, 2001, 1998 by Pearson Education, Inc.
Upper Saddle River, New Jersey 07458 • All rights reserved

AND Operations with AND gates

- The **AND** operation is similar to multiplication:

X* = *A* • *B* • *C — Read as "***X*** equals ***A* AND *B* AND *C***"

The • sign does *not* stand for ordinary multiplication—it stands for the **AND** operation.

*x is true (1) when A **AND** B **AND** C are true (1)*

AND

A	B	x = A · B
0	0	0
0	1	0
1	0	0
1	1	1

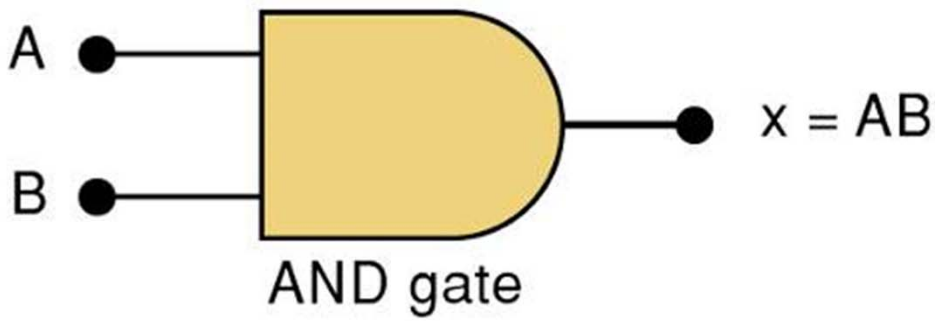

Truth table — Gate symbol.

Copyright © 2011, 2007, 2004, 2001, 1998 by Pearson Education, Inc.
Upper Saddle River, New Jersey 07458 • All rights reserved

AND Operations with AND gates

Truth table/circuit symbol for a three input AND gate.

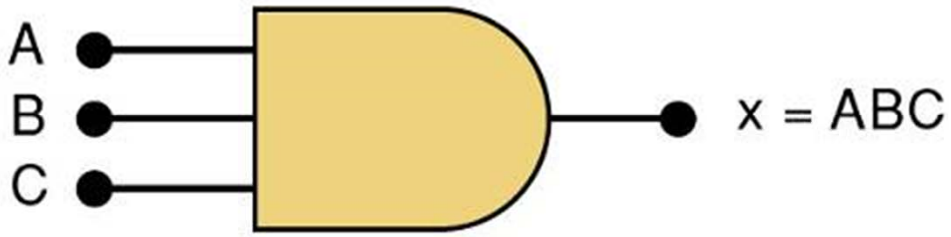

A	B	C	x = ABC
0	0	0	0
0	0	1	0
0	1	0	0
0	1	1	0
1	0	0	0
1	0	1	0
1	1	0	0
1	1	1	1

Copyright © 2011, 2007, 2004, 2001, 1998 by Pearson Education, Inc.
Upper Saddle River, New Jersey 07458 • All rights reserved

AND / OR

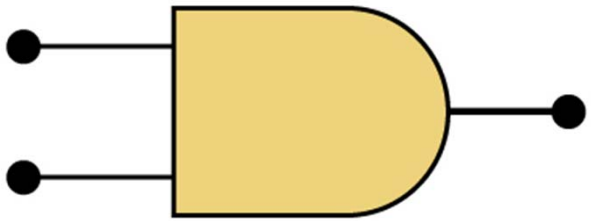

The AND symbol on a logic-circuit diagram tells you output will go HIGH *only* when *all* inputs are HIGH.

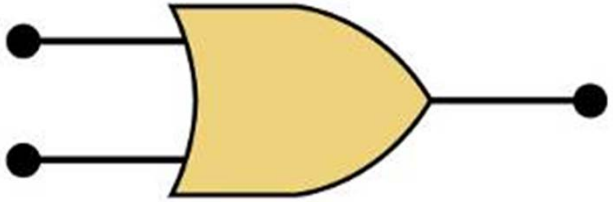

The OR symbol means the output will go HIGH when *any* input is HIGH.

Copyright © 2011, 2007, 2004, 2001, 1998 by Pearson Education, Inc.
Upper Saddle River, New Jersey 07458 • All rights reserved

NOT Operation

- The Boolean expression for the **NOT** operation:

$$X = \overline{A}$$ — Read as: "***X*** equals **NOT *A***"

"***X*** equals the *inverse* of ***A***"

"***X*** equals the *complement* of ***A***"

The overbar represents the **NOT** operation.

$$A' = \overline{A}$$

Another indicator for inversion is the prime symbol (').

NOT

A	$x = \overline{A}$
0	1
1	0

NOT Truth Table

Copyright © 2011, 2007, 2004, 2001, 1998 by Pearson Education, Inc.
Upper Saddle River, New Jersey 07458 • All rights reserved

NOT Operation

A NOT circuit—commonly called an INVERTER.

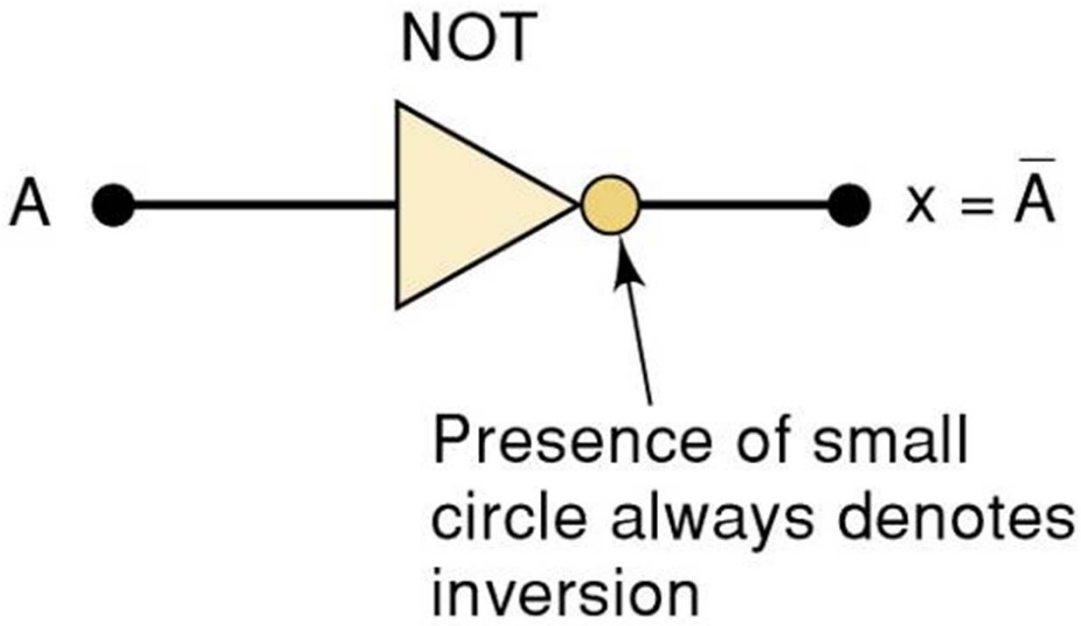

This circuit *always* has only a single input, and the out-put logic level is always *opposite* to the logic level of this input.

Copyright © 2011, 2007, 2004, 2001, 1998 by Pearson Education, Inc.
Upper Saddle River, New Jersey 07458 • All rights reserved

NOT Operation

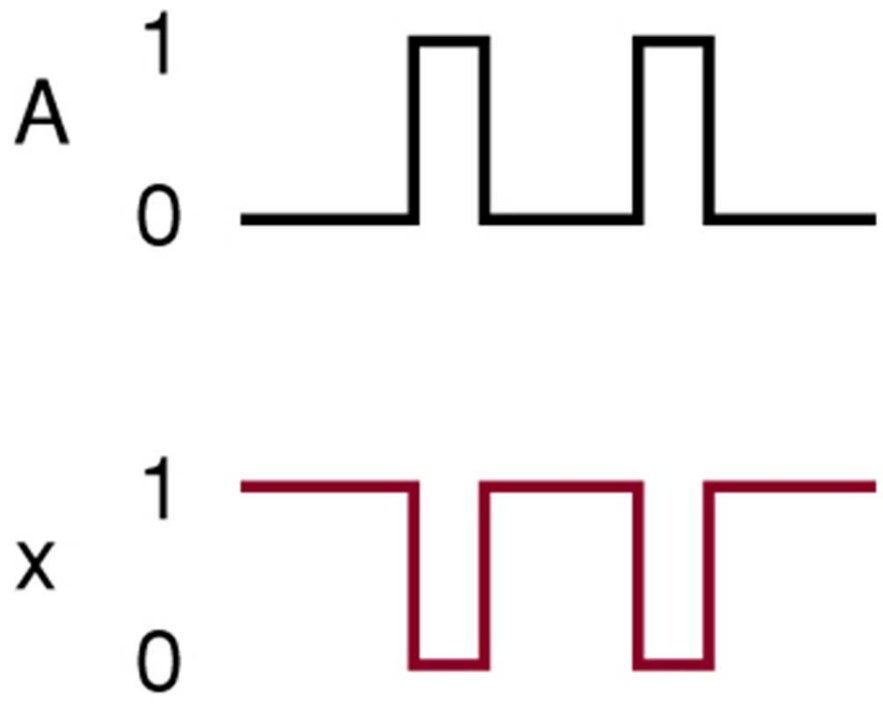

The INVERTER inverts (*complements*) the input signal at all points on the waveform.

Whenever the input = 0, output = 1, and vice versa.

Copyright © 2011, 2007, 2004, 2001, 1998 by Pearson Education, Inc.
Upper Saddle River, New Jersey 07458 • All rights reserved

Summarized rules for OR, AND and NOT

OR	*AND*	*NOT*
$0 + 0 = 0$	$0 \cdot 0 = 0$	$\overline{0} = 1$
$0 + 1 = 1$	$0 \cdot 1 = 0$	$\overline{1} = 0$
$1 + 0 = 1$	$1 \cdot 0 = 0$	
$1 + 1 = 1$	$1 \cdot 1 = 1$	

These three basic Boolean operations can describe any logic circuit.

Copyright © 2011, 2007, 2004, 2001, 1998 by Pearson Education, Inc.
Upper Saddle River, New Jersey 07458 • All rights reserved

Describing Logic Circuits Algebraically

- If an expression contains both **AND** and **OR** gates, the **AND** operation will be performed first.

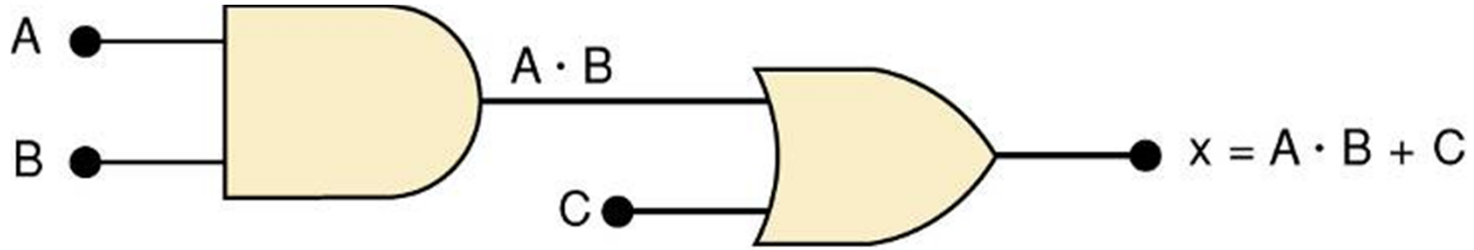

- Unless there is a parenthesis in the expression.

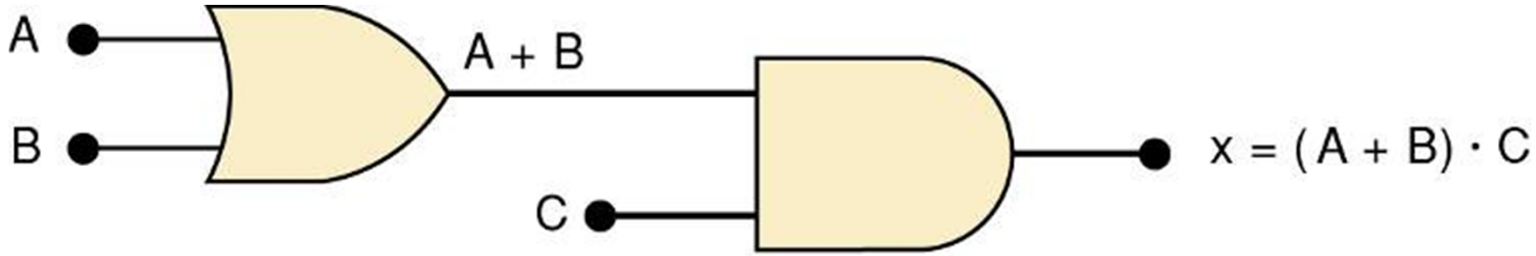

Copyright © 2011, 2007, 2004, 2001, 1998 by Pearson Education, Inc.
Upper Saddle River, New Jersey 07458 • All rights reserved

Describing Logic Circuits Algebraically

- Whenever an INVERTER is present, output is equivalent to input, with a bar over it.

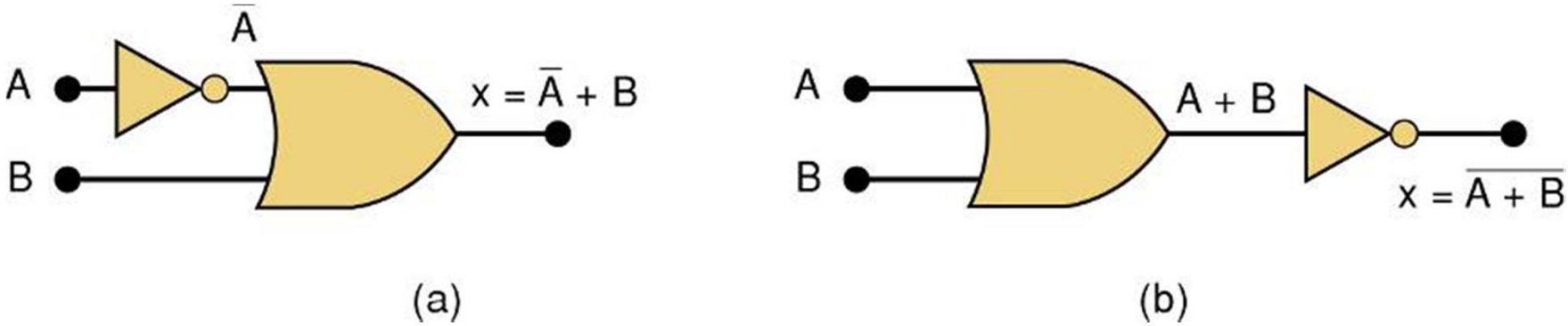

  - Input *A* through an inverter equals $\overline{A}$.

Copyright © 2011, 2007, 2004, 2001, 1998 by Pearson Education, Inc.
Upper Saddle River, New Jersey 07458 • All rights reserved

Describing Logic Circuits Algebraically

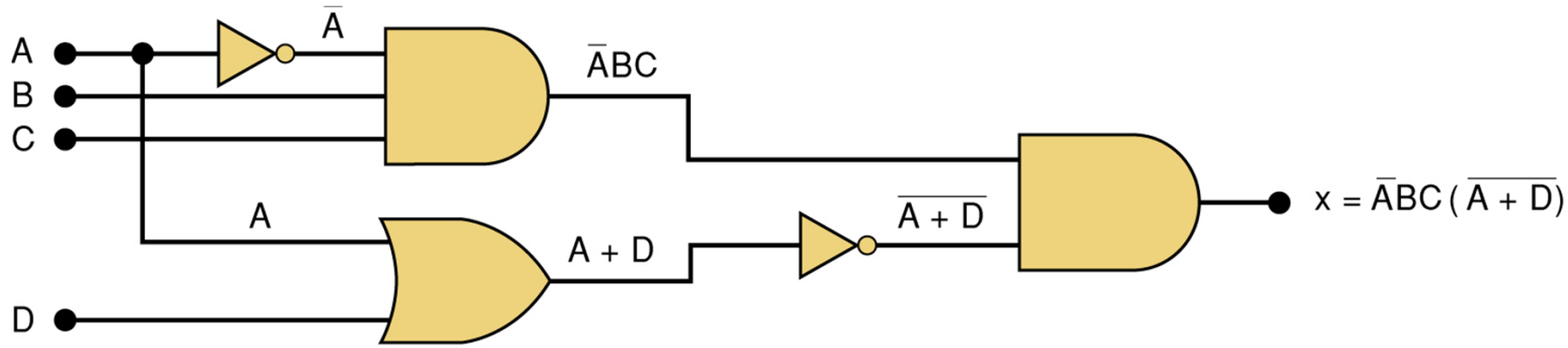

- Further examples…

Copyright © 2011, 2007, 2004, 2001, 1998 by Pearson Education, Inc.
Upper Saddle River, New Jersey 07458 • All rights reserved

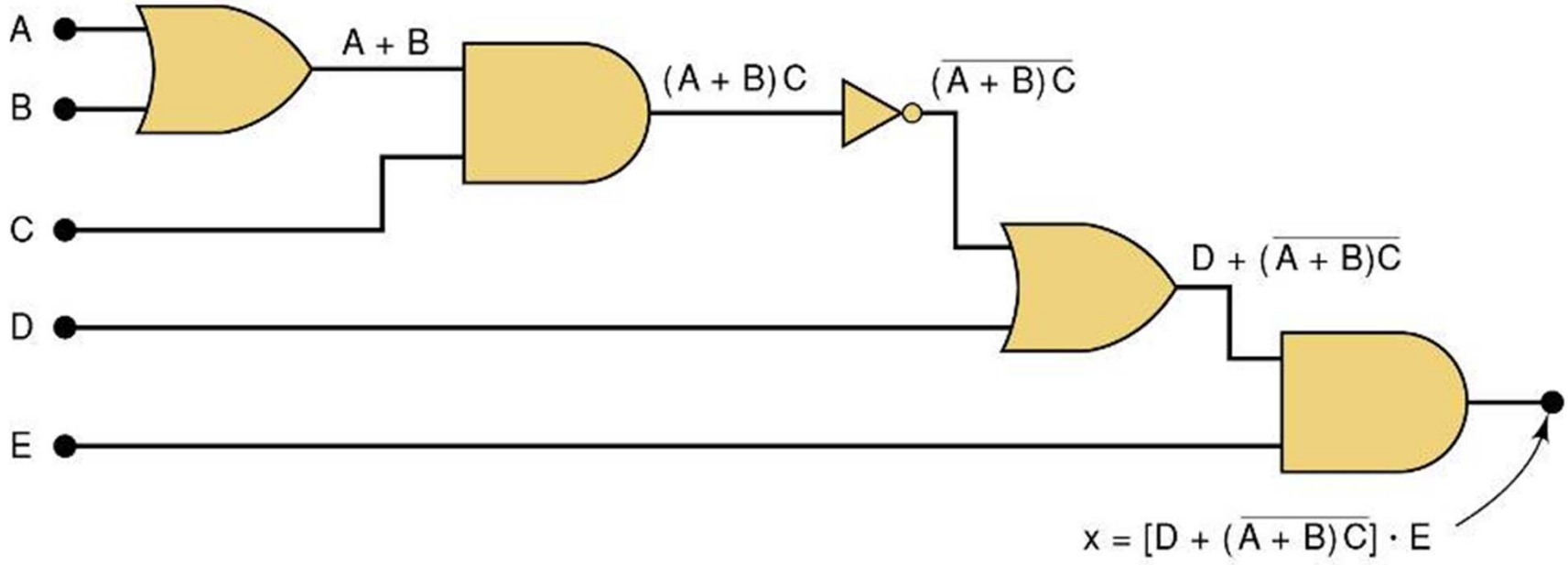

- Further examples…

Copyright © 2011, 2007, 2004, 2001, 1998 by Pearson Education, Inc.
Upper Saddle River, New Jersey 07458 • All rights reserved

Evaluating Logic Circuit Outputs

- Rules for evaluating a Boolean expression:
  - Perform all inversions of single terms.
  - Perform all operations within parenthesis.
  - Perform **AND** operation before an **OR** operation unless parenthesis indicate otherwise.
  - If an expression has a bar over it, perform operations inside the expression, and then invert the result.

Copyright © 2011, 2007, 2004, 2001, 1998 by Pearson Education, Inc.
Upper Saddle River, New Jersey 07458 • All rights reserved

Evaluating Logic Circuit Outputs

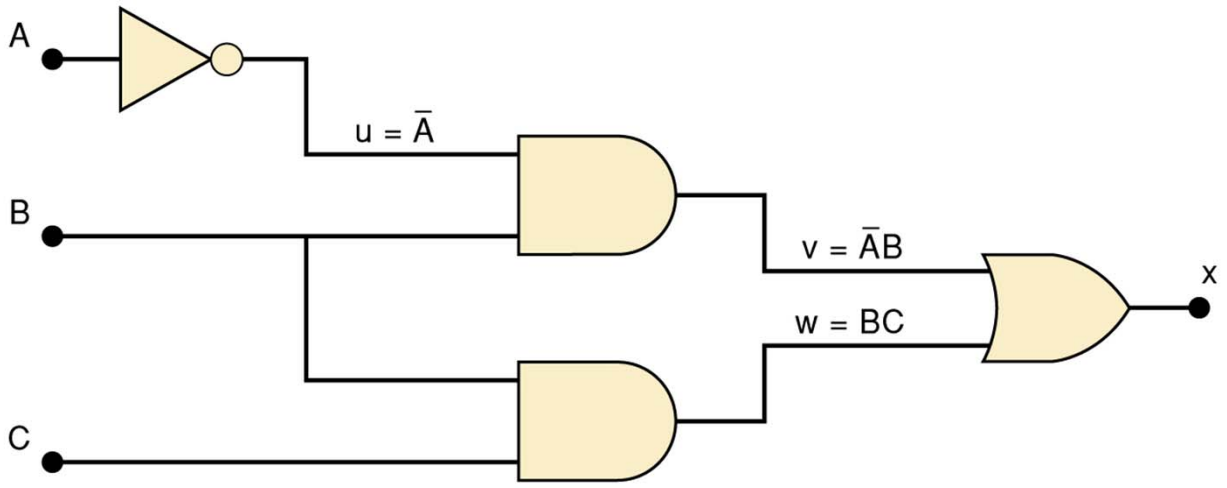

- The best way to analyze a circuit made up of multiple logic gates is to use a truth table.
  - It allows you to analyze one gate or logic combination at a time.
  - It allows you to easily double-check your work.
  - When you are done, you have a table of tremendous benefit in troubleshooting the logic circuit.

Copyright © 2011, 2007, 2004, 2001, 1998 by Pearson Education, Inc.
Upper Saddle River, New Jersey 07458 • All rights reserved

Evaluating Logic Circuit Outputs

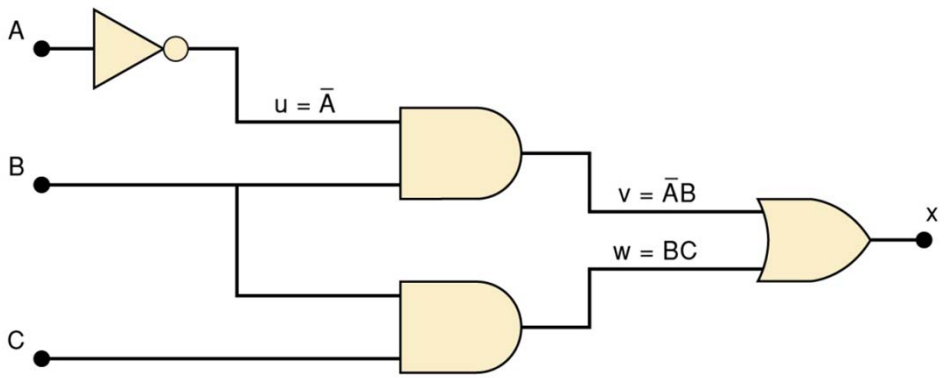

- The first step after listing all input combinations is to create a column in the truth table for each intermediate signal (node).

A	B	C	u= $\overline{A}$	v= $\overline{A}B$	w= BC	x= v+w
0	0	0	1			
0	0	1	1			
0	1	0	1			
0	1	1	1			
1	0	0	0			
1	0	1	0			
1	1	0	0			
1	1	1	0			

Node *u* has been filled as the complement of *A*

Copyright © 2011, 2007, 2004, 2001, 1998 by Pearson Education, Inc.
Upper Saddle River, New Jersey 07458 • All rights reserved

Evaluating Logic Circuit Outputs

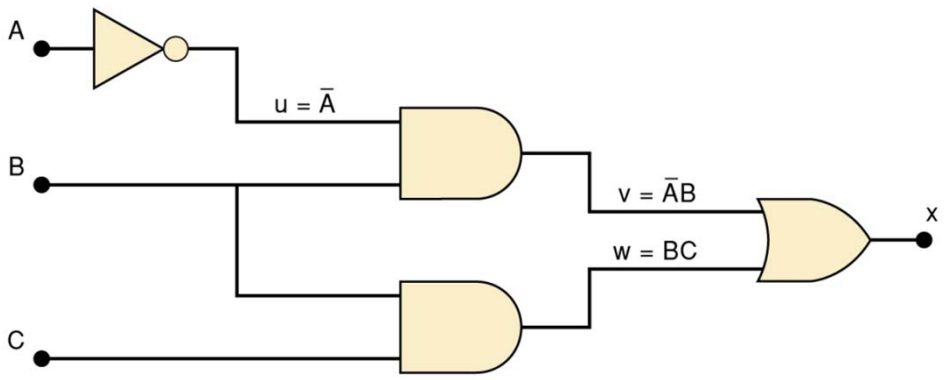

- The next step is to fill in the values for column *v.*

A	B	C	u= $\overline{A}$	v= $\overline{A}B$	w= BC	x= v+w
0	0	0	1	0		
0	0	1	1	0		
0	1	0	1	1		
0	1	1	1	1		
1	0	0	0	0		
1	0	1	0	0		
1	1	0	0	0		
1	1	1	0	0		

v =*AB* — Node *v* should be HIGH when *A* (node *u*) is HIGH **AND** *B* is HIGH

Copyright © 2011, 2007, 2004, 2001, 1998 by Pearson Education, Inc.
Upper Saddle River, New Jersey 07458 • All rights reserved

Evaluating Logic Circuit Outputs

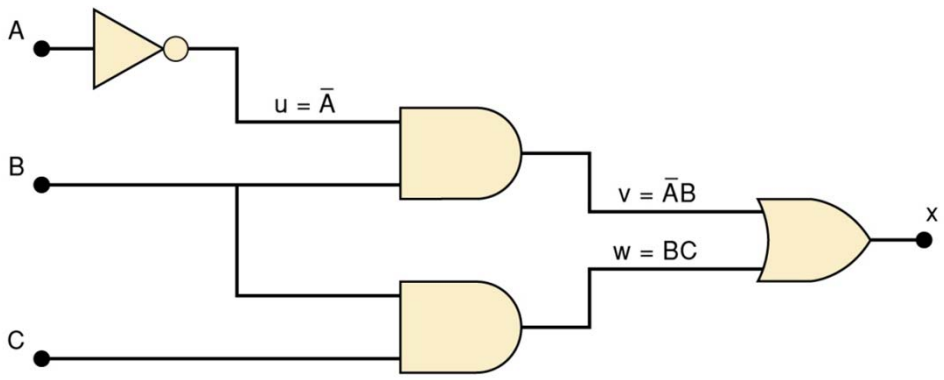

- The third step is to predict the values at node *w* which is the logical product of *BC*.

A	B	C	u= Ā	v= ĀB	w= BC	x= v+w
0	0	0	1	0	0	
0	0	1	1	0	0	
0	1	0	1	1	0	
0	1	1	1	1	1	
1	0	0	0	0	0	
1	0	1	0	0	0	
1	1	0	0	0	0	
1	1	1	0	0	1	

This column is HIGH whenever *B* is HIGH **AND** *C* is HIGH

Copyright © 2011, 2007, 2004, 2001, 1998 by Pearson Education, Inc.
Upper Saddle River, New Jersey 07458 • All rights reserved

3-7 Evaluating Logic Circuit Outputs

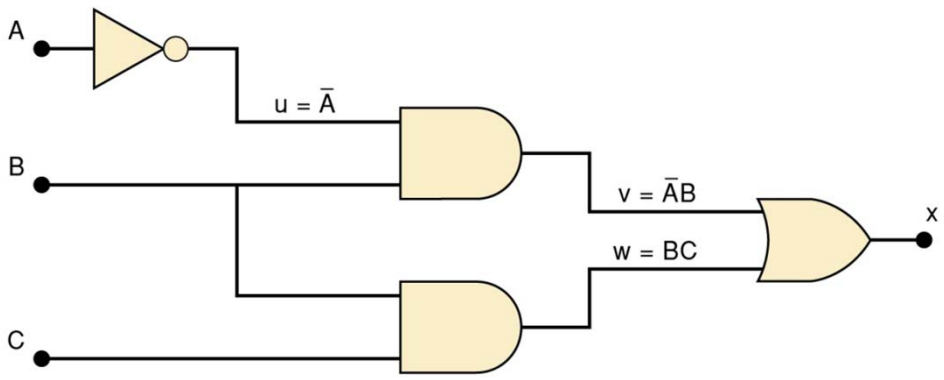

- The final step is to logically combine columns *v* and *w* to predict the output *x*.

A	B	C	u= Ā	v= ĀB	w= BC	x= v+w
0	0	0	1	0	0	0
0	0	1	1	0	0	0
0	1	0	1	1	0	1
0	1	1	1	1	1	1
1	0	0	0	0	0	0
1	0	1	0	0	0	0
1	1	0	0	0	0	0
1	1	1	0	0	1	1

Since $x = v + w$, the *x* output will be HIGH when *v* **OR** *w* is HIGH

Copyright © 2011, 2007, 2004, 2001, 1998 by Pearson Education, Inc.
Upper Saddle River, New Jersey 07458 • All rights reserved

Evaluating Logic Circuit Outputs

- Output logic levels can be determined directly from a circuit diagram.
  - Output of each gate is noted until final output is found.
    - Technicians frequently use this method.

Copyright © 2011, 2007, 2004, 2001, 1998 by Pearson Education, Inc.
Upper Saddle River, New Jersey 07458 • All rights reserved

Evaluating Logic Circuit Outputs

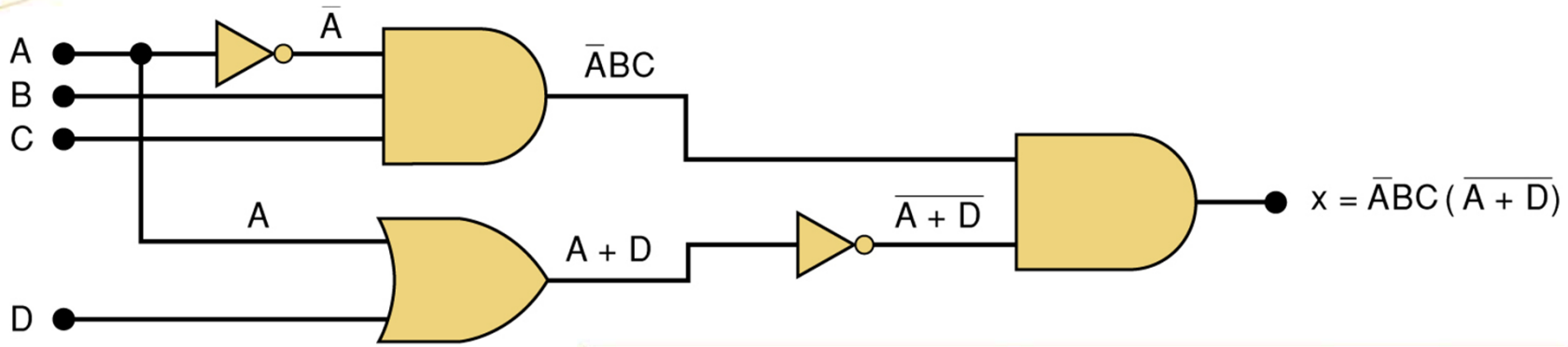

Table of logic state at each node of the circuit shown.

A	B	C	D	$t = \overline{A}BC$	$u = A + D$	$v = \overline{A + D}$	$x = tv$
0	0	0	0	0	0	1	0
0	0	0	1	0	1	0	0
0	0	1	0	0	0	1	0
0	0	1	1	0	1	0	0
0	1	0	0	0	0	1	0
0	1	0	1	0	1	0	0
0	1	1	0	1	0	1	1
0	1	1	1	1	1	0	0
1	0	0	0	0	1	0	0
1	0	0	1	0	1	0	0
1	0	1	0	0	1	0	0
1	0	1	1	0	1	0	0
1	1	0	0	0	1	0	0
1	1	0	1	0	1	0	0
1	1	1	0	0	1	0	0
1	1	1	1	0	1	0	0

Copyright © 2011, 2007, 2004, 2001, 1998 by Pearson Education, Inc.
Upper Saddle River, New Jersey 07458 • All rights reserved

Implementing Circuits From Boolean Expressions

- It is important to be able to draw a logic circuit from a Boolean expression.
  - The expression $X = A \bullet B \bullet C$, could be drawn as a three input **AND** gate.
  - A circuit defined by $X = A + \overline{B}$, would use a two-input **OR** gate with an INVERTER on one of the inputs.

Copyright © 2011, 2007, 2004, 2001, 1998 by Pearson Education, Inc.
Upper Saddle River, New Jersey 07458 • All rights reserved

Implementing Circuits From Boolean Expressions

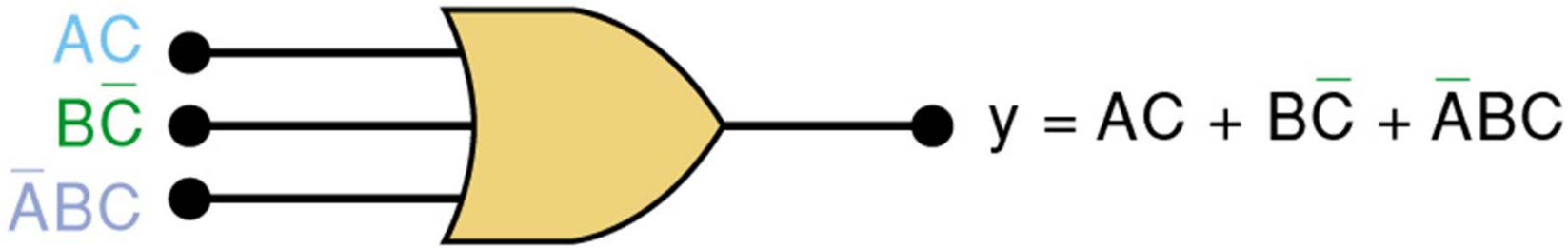

A circuit with output $y = AC + B\overline{C} + \overline{A}BC$ contains three terms which are **OR**ed together.

…and requires a three-input **OR** gate.

Copyright © 2011, 2007, 2004, 2001, 1998 by Pearson Education, Inc.
Upper Saddle River, New Jersey 07458 • All rights reserved

Implementing Circuits From Boolean Expressions

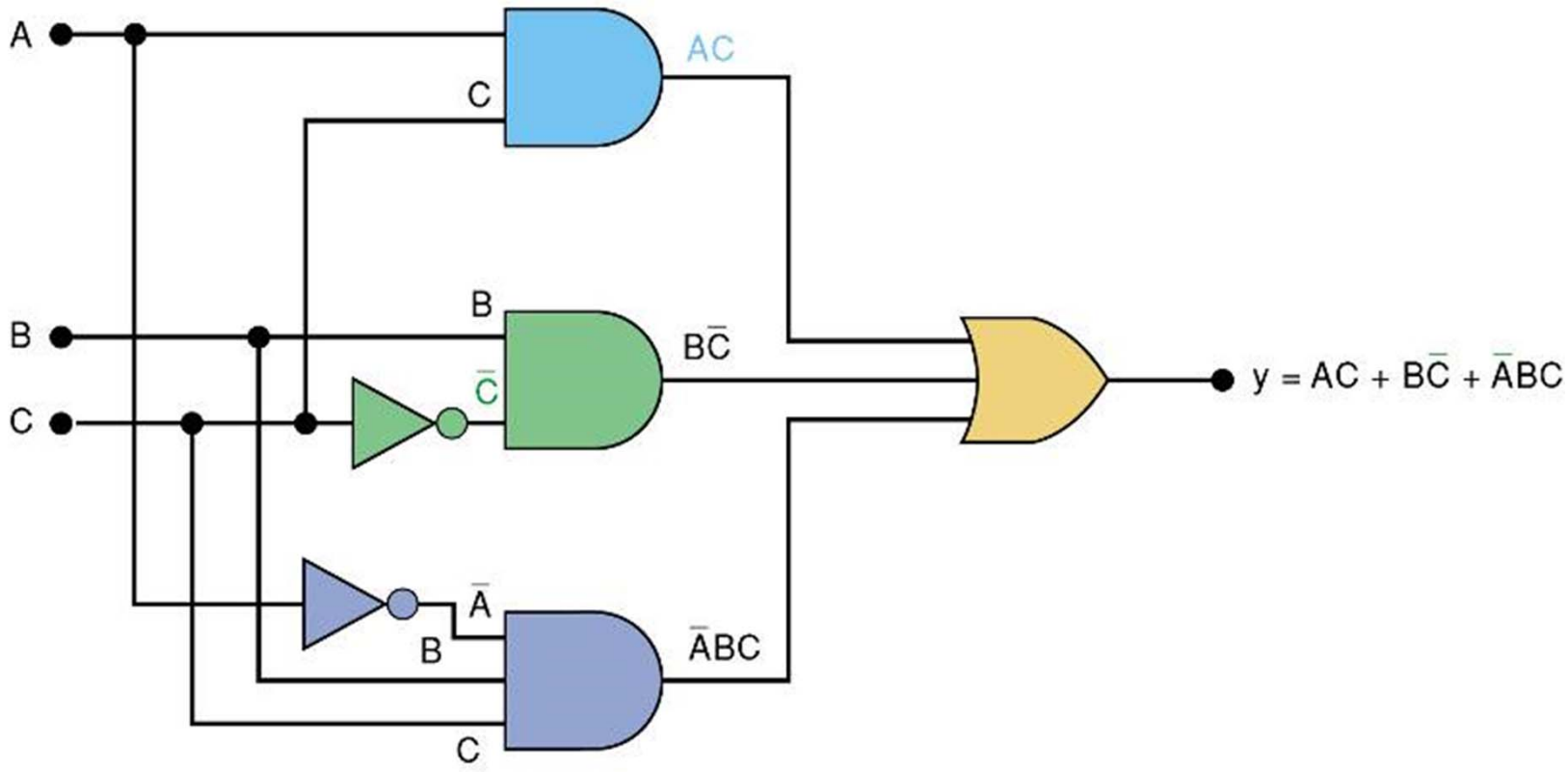

- Each **OR** gate input is an **AND** product term,
  - An **AND** gate with appropriate inputs can be used to generate each of these terms.

Copyright © 2011, 2007, 2004, 2001, 1998 by Pearson Education, Inc.
Upper Saddle River, New Jersey 07458 • All rights reserved

Implementing Circuits From Boolean Expressions

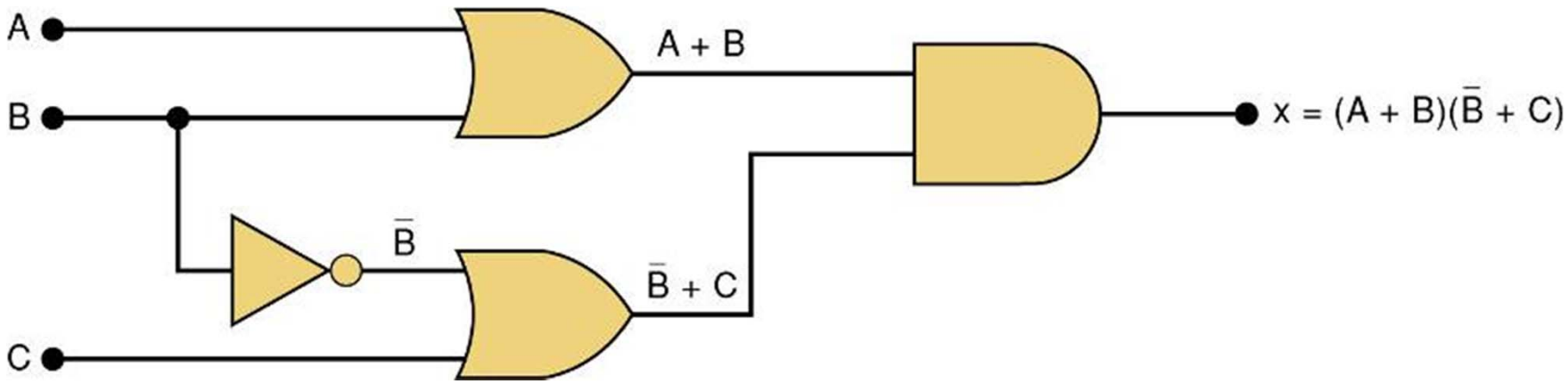

Circuit diagram to implement $x = (A + B)(\overline{B} + C)$

Copyright © 2011, 2007, 2004, 2001, 1998 by Pearson Education, Inc.
Upper Saddle River, New Jersey 07458 • All rights reserved

NOR Gates and NAND Gates

- Combine basic **AND**, **OR**, and **NOT** operations.
  - Simplifying the writing of Boolean expressions
- Output of **NAND** and **NOR** gates may be found by determining the output of an **AND** or **OR** gate, and inverting it.
  - The truth tables for **NOR** and **NAND** gates show the complement of truth tables for **OR** and **AND** gates.

Copyright © 2011, 2007, 2004, 2001, 1998 by Pearson Education, Inc.
Upper Saddle River, New Jersey 07458 • All rights reserved

NOR Gates and NAND Gates

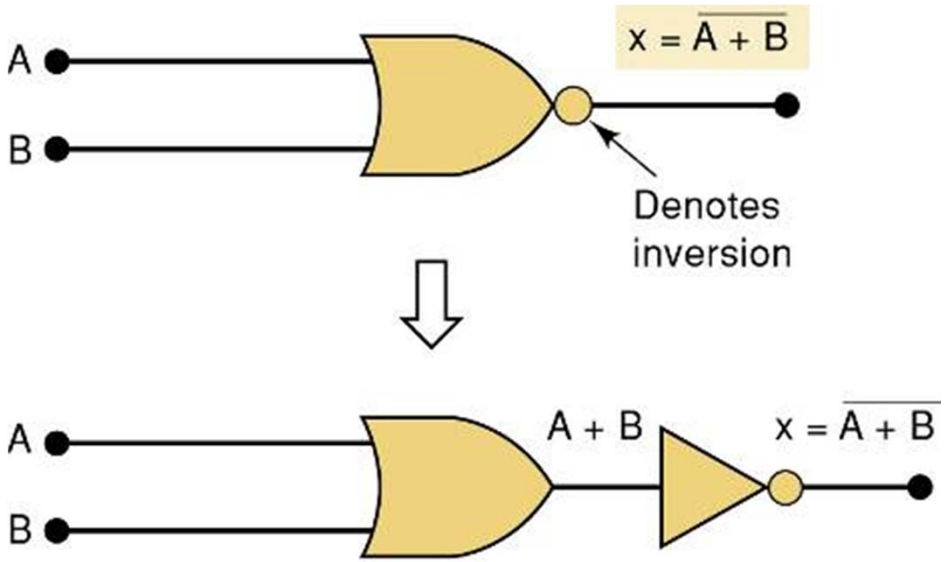

- The **NOR** gate is an inverted **OR** gate.
  - An inversion "bubble" is placed at the output of the **OR** gate, making the Boolean output expression $\boldsymbol{x = \overline{A + B}}$

		OR	NOR
A	B	A + B	$\overline{A + B}$
0	0	0	1
0	1	1	0
1	0	1	0
1	1	1	0

Copyright © 2011, 2007, 2004, 2001, 1998 by Pearson Education, Inc.
Upper Saddle River, New Jersey 07458 • All rights reserved

NOR Gates and NAND Gates

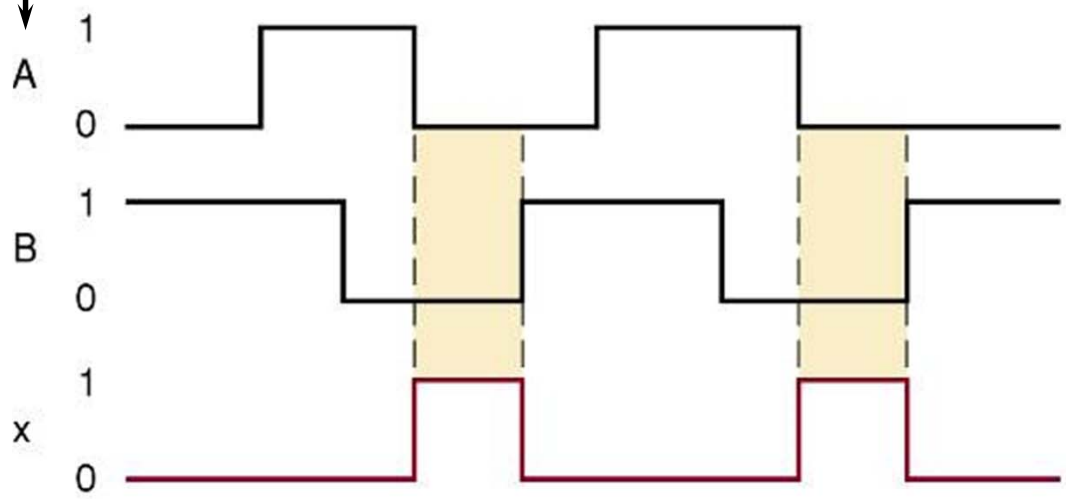

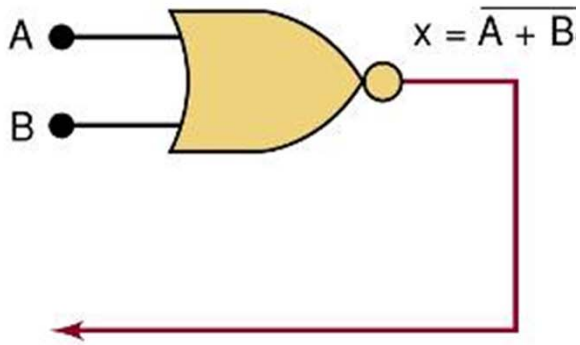

Output waveform of a **NOR** gate for the input waveforms shown here.

Copyright © 2011, 2007, 2004, 2001, 1998 by Pearson Education, Inc.
Upper Saddle River, New Jersey 07458 • All rights reserved

NOR Gates and NAND Gates

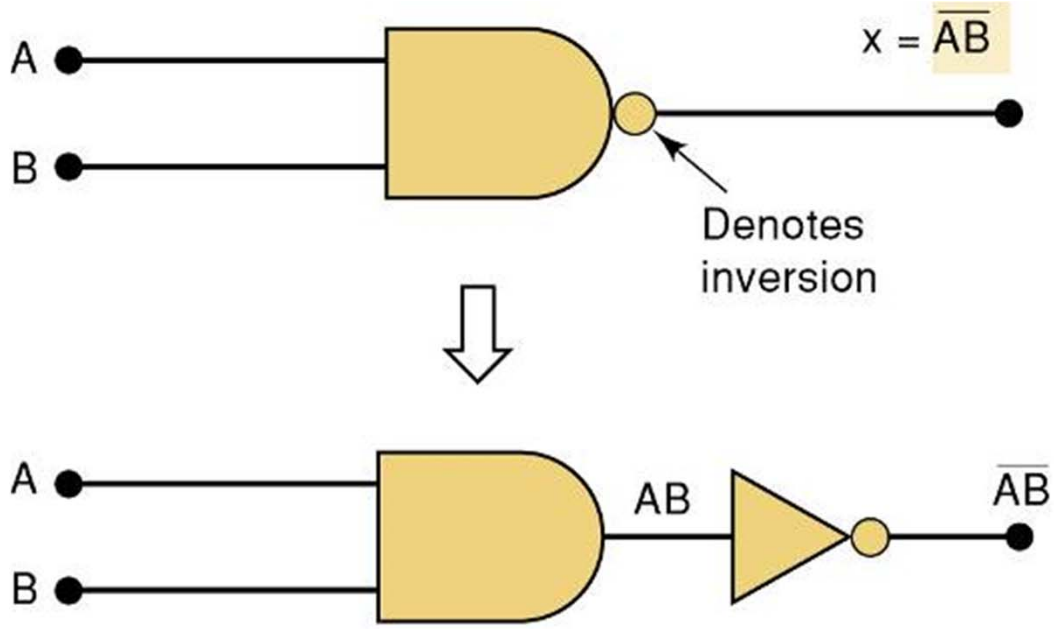

- The **NAND** gate is an inverted **AND** gate.
  - An inversion "bubble" is placed at the output of the **AND** gate, making the Boolean output expression $\boldsymbol{x = \overline{AB}}$

		AND	NAND
A	B	AB	$\overline{AB}$
0	0	0	1
0	1	0	1
1	0	0	1
1	1	1	0

Copyright © 2011, 2007, 2004, 2001, 1998 by Pearson Education, Inc.
Upper Saddle River, New Jersey 07458 • All rights reserved

NOR Gates and NAND Gates

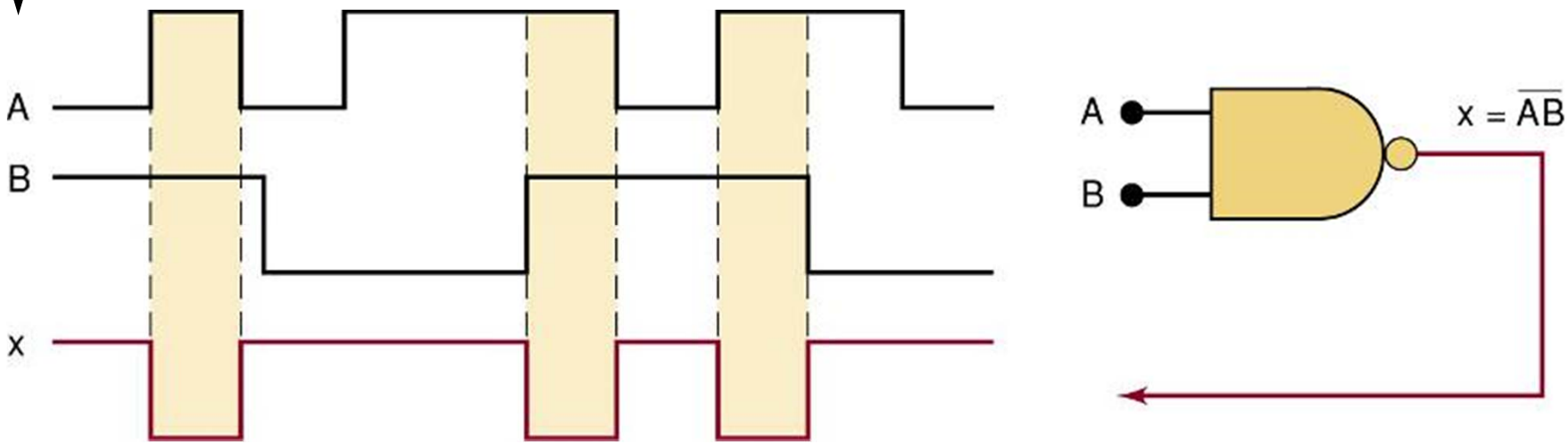

Output waveform of a **NAND** gate for the input waveforms shown here.

Copyright © 2011, 2007, 2004, 2001, 1998 by Pearson Education, Inc.
Upper Saddle River, New Jersey 07458 • All rights reserved

NOR Gates and NAND Gates

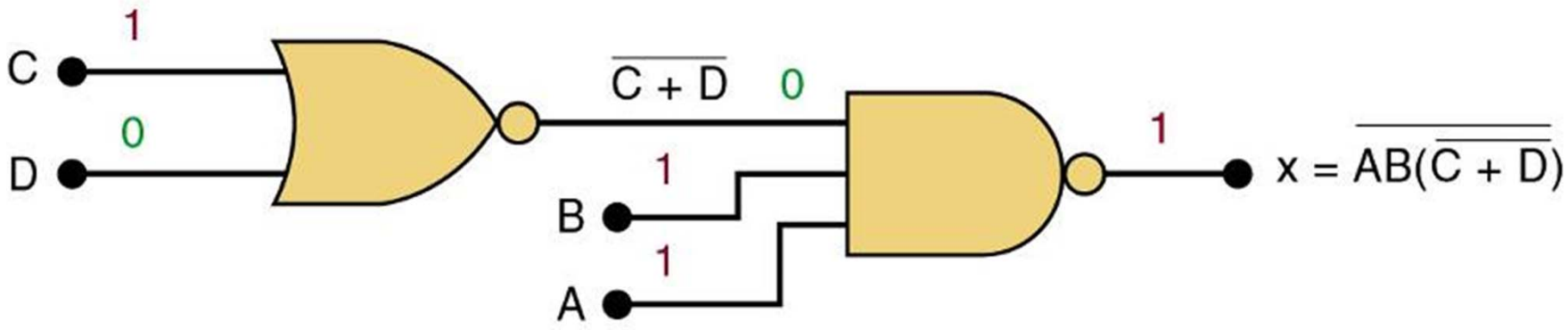

Logic circuit with the expression $x = \overline{AB \bullet (\overline{C + D})}$ using only **NOR** and **NAND** gates.

Copyright © 2011, 2007, 2004, 2001, 1998 by Pearson Education, Inc.
Upper Saddle River, New Jersey 07458 • All rights reserved

Boolean Theorems

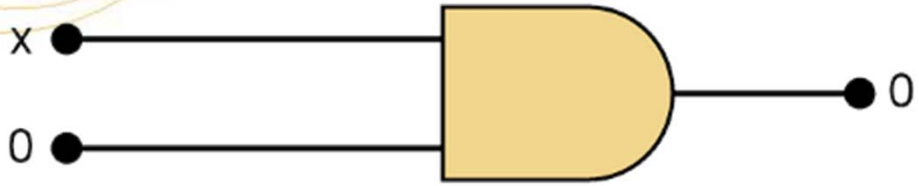

(1) $x \cdot 0 = 0$

Theorem (1) states that if any variable is ANDed with 0, the result must be 0.

Theorem (2) is also obvious by comparison with ordinary multiplication.

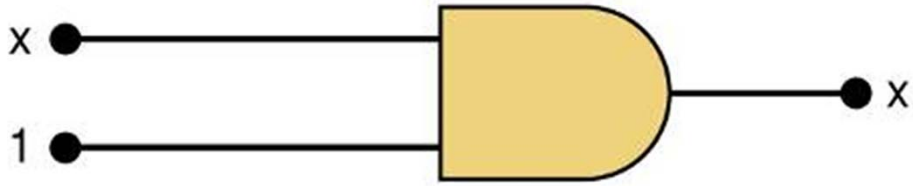

(2)

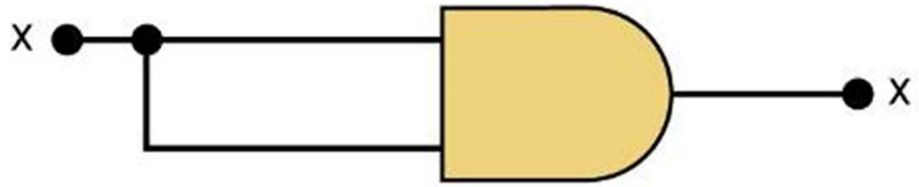

$x \cdot 1 = x$

(3) $x \cdot x = x$

Prove Theorem (3) by trying each case.
If $x = 0$, then $0 \cdot 0 = 0$
If $x = 1$, then $1 \cdot 1 = 1$
Thus, $x \cdot x = x$

Theorem (4) can be proved in the same manner.

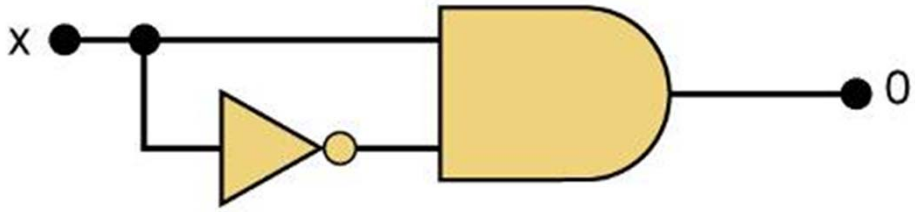

(4) $x \cdot \bar{x} = 0$

Copyright © 2011, 2007, 2004, 2001, 1998 by Pearson Education, Inc.
Upper Saddle River, New Jersey 07458 • All rights reserved

Boolean Theorems

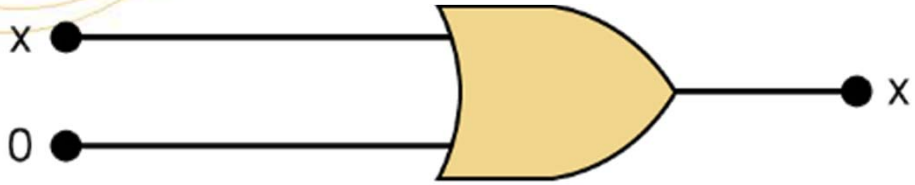

(5) $x + 0 = x$

Theorem (5) is straightforward, as 0 *added* to anything does not affect value, either in regular addition or in OR addition.

Theorem (6) states that if any variable is ORed with 1, the is always 1. Check values: 0 + 1 = 1 and 1 + 1 = 1.

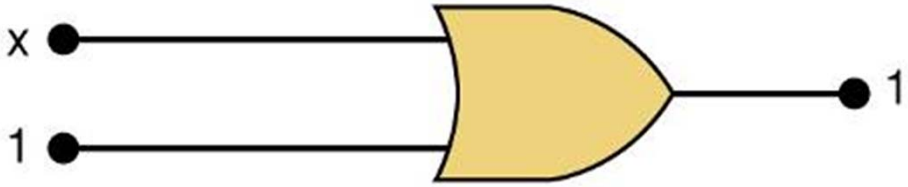

(6)

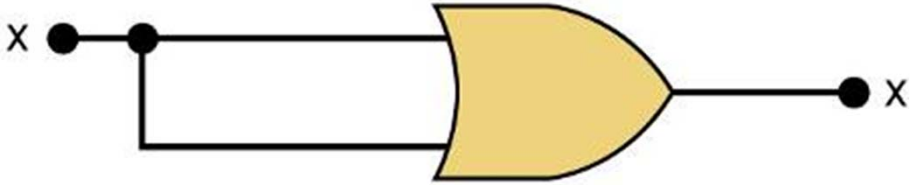

$x + 1 = 1$

(7) $x + x = x$

Theorem (7) can be proved by checking for both values of x: 0 + 0 = 0 and 1 + 1 = 1.

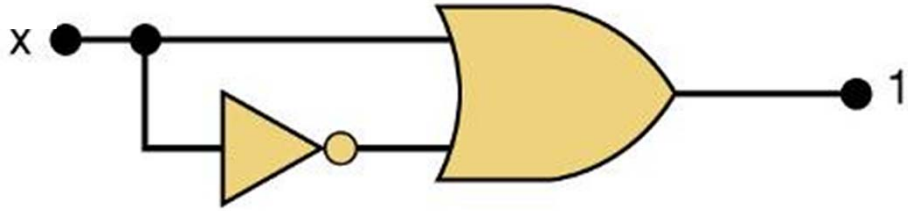

(8) $x + \overline{x} = 1$

Theorem (8) can be proved similarly.

Copyright © 2011, 2007, 2004, 2001, 1998 by Pearson Education, Inc.
Upper Saddle River, New Jersey 07458 • All rights reserved

Multivariable Theorems

Commutative laws

(9) $x + y = y + x$

(10) $x \cdot y = y \cdot x$

Associative laws

(11) $x + (y + z) = (x + y) + z = x + y + z$

(12) $x(yz) = (xy)z = xyz$

Distributive law

(13a) $x(y + z) = xy + xz$

(13b) $(w + x)(y + z) = wy + xy + wz + xz$

Copyright © 2011, 2007, 2004, 2001, 1998 by Pearson Education, Inc.
Upper Saddle River, New Jersey 07458 • All rights reserved

Multivariable Theorems

Theorems (14) and (15) do not have counterparts in ordinary algebra. Each can be proved by trying all possible cases for *x* and *y*.

$$(14) \quad x + xy = x$$
$$(15a) \quad x + xy = x + y$$
$$(15b) \quad \bar{x} + xy = \bar{x} + y$$

Analysis table & factoring for Theorem (14)

$$\begin{aligned} x + xy &= x(1 + y) \\ &= x \cdot 1 && \text{[using theorem (6)]} \\ &= x && \text{[using theorem (2)]} \end{aligned}$$

x	y	xy	x + xy
0	0	0	0
0	1	0	0
1	0	0	1
1	1	1	1

Copyright © 2011, 2007, 2004, 2001, 1998 by Pearson Education, Inc.
Upper Saddle River, New Jersey 07458 • All rights reserved

DeMorgan's Theorems

- **DeMorgan's theorems** are extremely useful in simplifying expressions in which a product or sum of variables is inverted.

$$(16) \quad (\overline{x + y}) = \overline{x} \cdot \overline{y}$$

Theorem (16) says inverting the OR sum of two variables is the same as inverting each variable individually, then ANDing the inverted variables.

$$(17) \quad (\overline{x \cdot y}) = \overline{x} + \overline{y}$$

Theorem (17) says inverting the AND product of two variables is the same as inverting each variable individually and then ORing them.

Each of DeMorgan's theorems can readily be proven by checking for all possible combinations of *x* and *y*.

Copyright © 2011, 2007, 2004, 2001, 1998 by Pearson Education, Inc.
Upper Saddle River, New Jersey 07458 • All rights reserved

Equivalent circuits implied by Theorem (16)

$$(16) \quad (\overline{x + y}) = \overline{x} \cdot \overline{y}$$

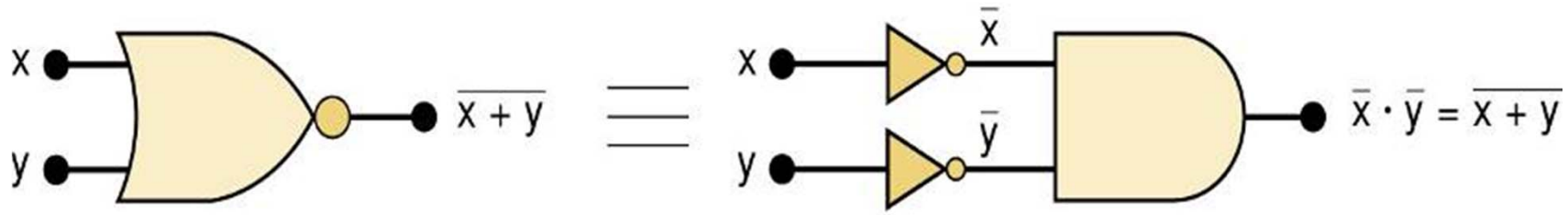

The alternative symbol for the NOR function.

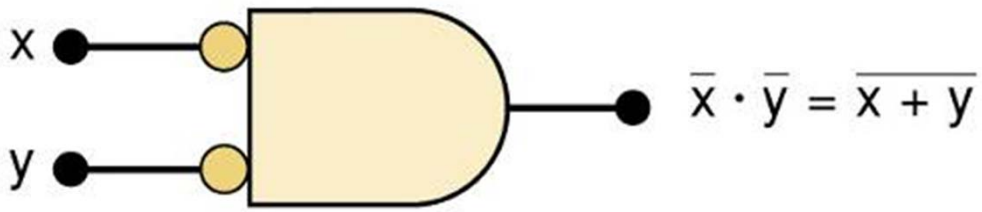

Copyright © 2011, 2007, 2004, 2001, 1998 by Pearson Education, Inc.
Upper Saddle River, New Jersey 07458 • All rights reserved

Equivalent circuits implied by Theorem (17)

$$(17) \quad \overline{(x \cdot y)} = \overline{x} + \overline{y}$$

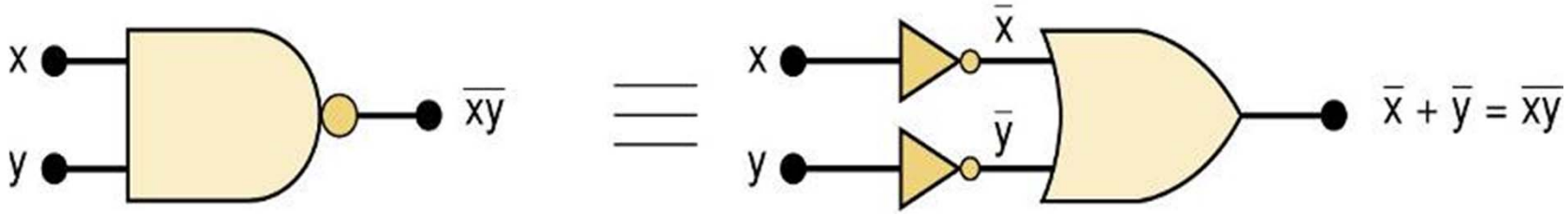

The alternative symbol for the NAND function.

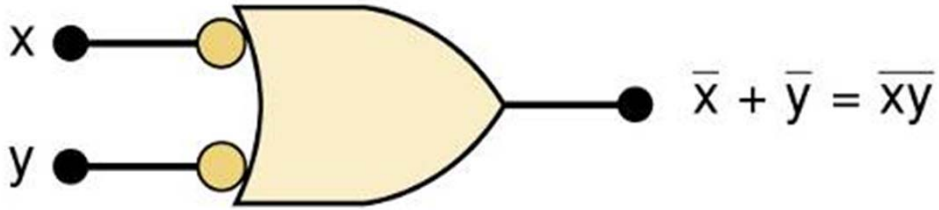

Copyright © 2011, 2007, 2004, 2001, 1998 by Pearson Education, Inc.
Upper Saddle River, New Jersey 07458 • All rights reserved

Universality of NAND and NOR Gates

- **NAND** or **NOR** gates can be used to create the three basic logic expressions.
  - **OR**, **AND**, and INVERT.
    - Provides flexibility—very useful in logic circuit design.

Copyright © 2011, 2007, 2004, 2001, 1998 by Pearson Education, Inc.
Upper Saddle River, New Jersey 07458 • All rights reserved

How combinations of NANDs or NORs are used to create the three logic functions.

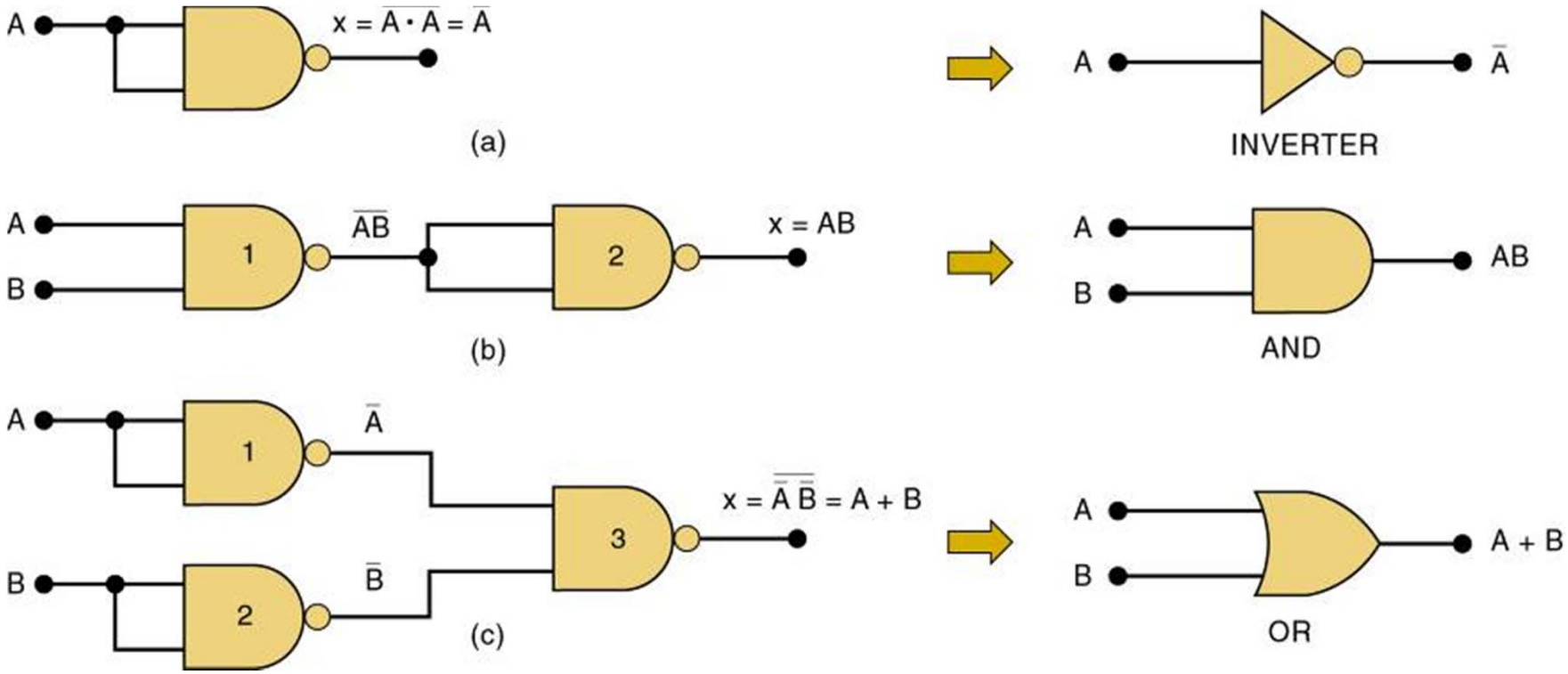

It is possible, however, to implement any logic expression using *only* NAND gates and no other type of gate, as shown.

Copyright © 2011, 2007, 2004, 2001, 1998 by Pearson Education, Inc.
Upper Saddle River, New Jersey 07458 • All rights reserved

Universality of NAND and NOR Gates

How combinations of NANDs or NORs are used to create the three logic functions.

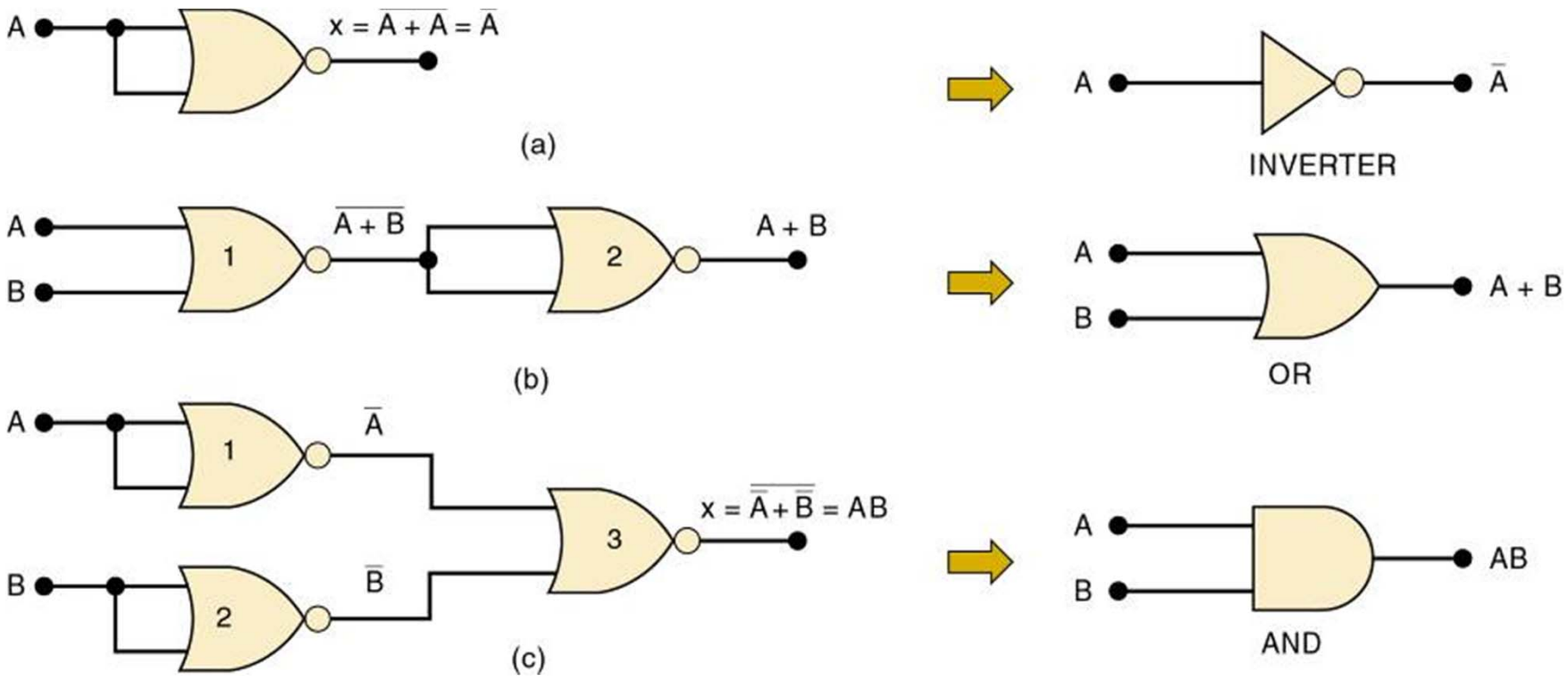

NOR gates can be arranged to implement any of the Boolean operations, as shown.

Copyright © 2011, 2007, 2004, 2001, 1998 by Pearson Education, Inc.
Upper Saddle River, New Jersey 07458 • All rights reserved

Universality of NAND and NOR Gates

A logic circuit to generate a signal *x*, that will go HIGH whenever conditions *A* and *B* exist simultaneously, or whenever conditions *C* and *D* exist simultaneously.

The logic expression will be $x = AB + CD$.

Each of the TTL ICs shown here will fulfill the function. Each IC is a *quad*, with *four* identical gates on one chip

74LS00

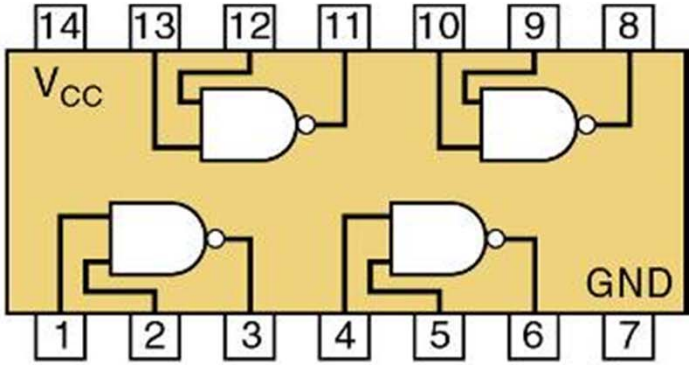

74LS32

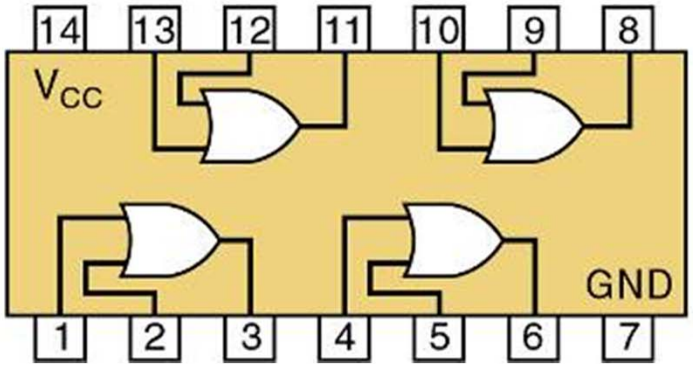

74LS08

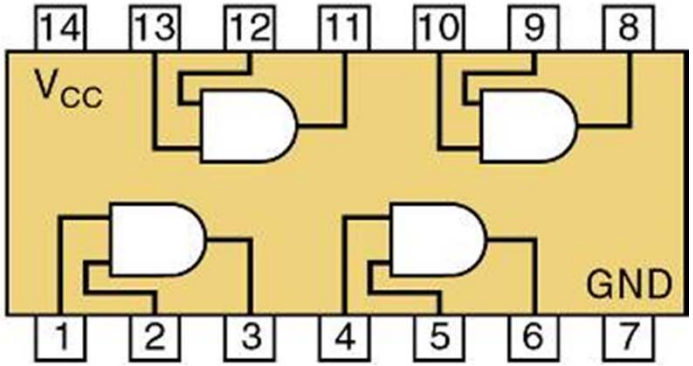

Copyright © 2011, 2007, 2004, 2001, 1998 by Pearson Education, Inc.
Upper Saddle River, New Jersey 07458 • All rights reserved

Possible Implementations # 1

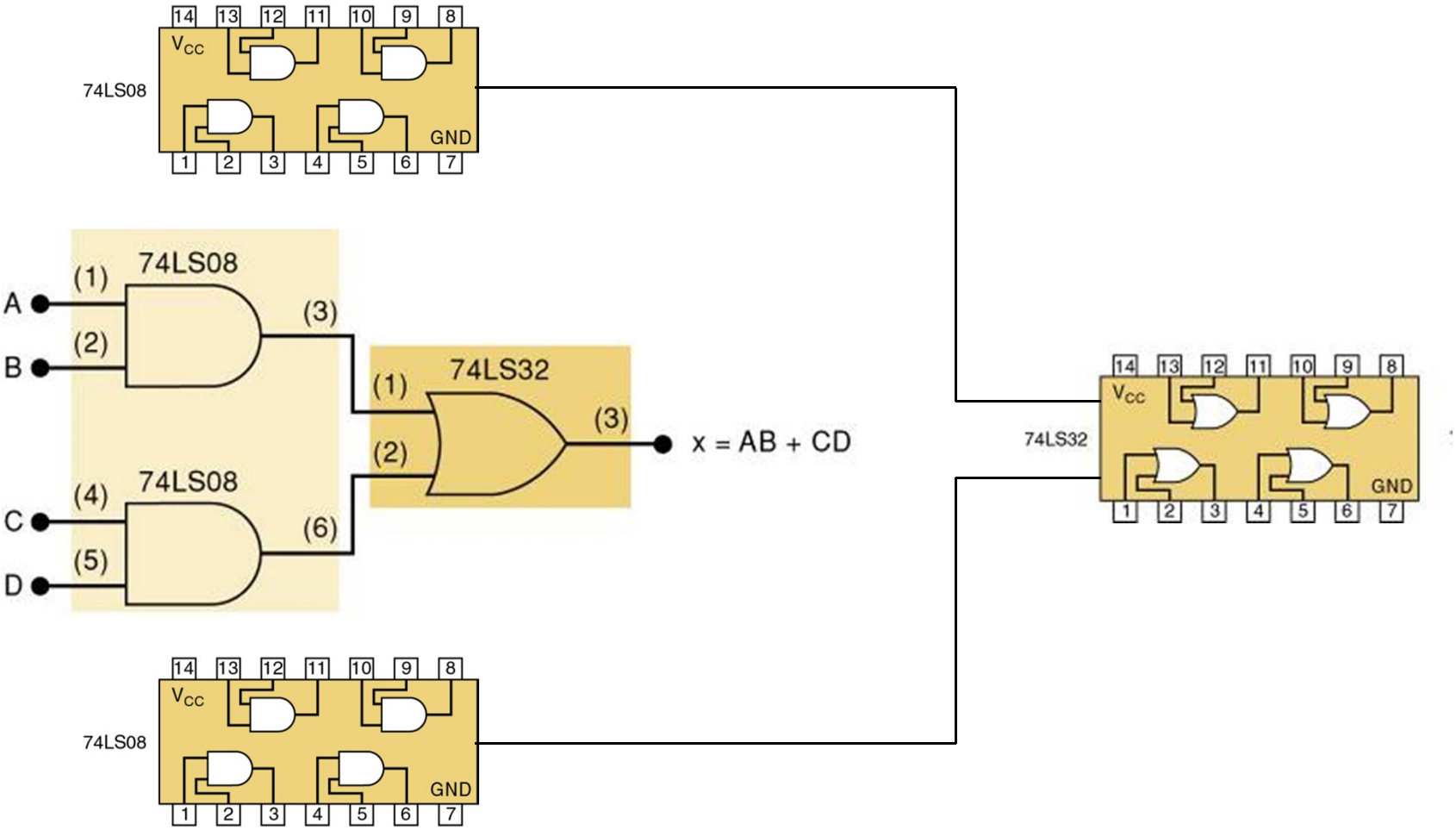

Copyright © 2011, 2007, 2004, 2001, 1998 by Pearson Education, Inc.
Upper Saddle River, New Jersey 07458 • All rights reserved

Possible Implementations #2

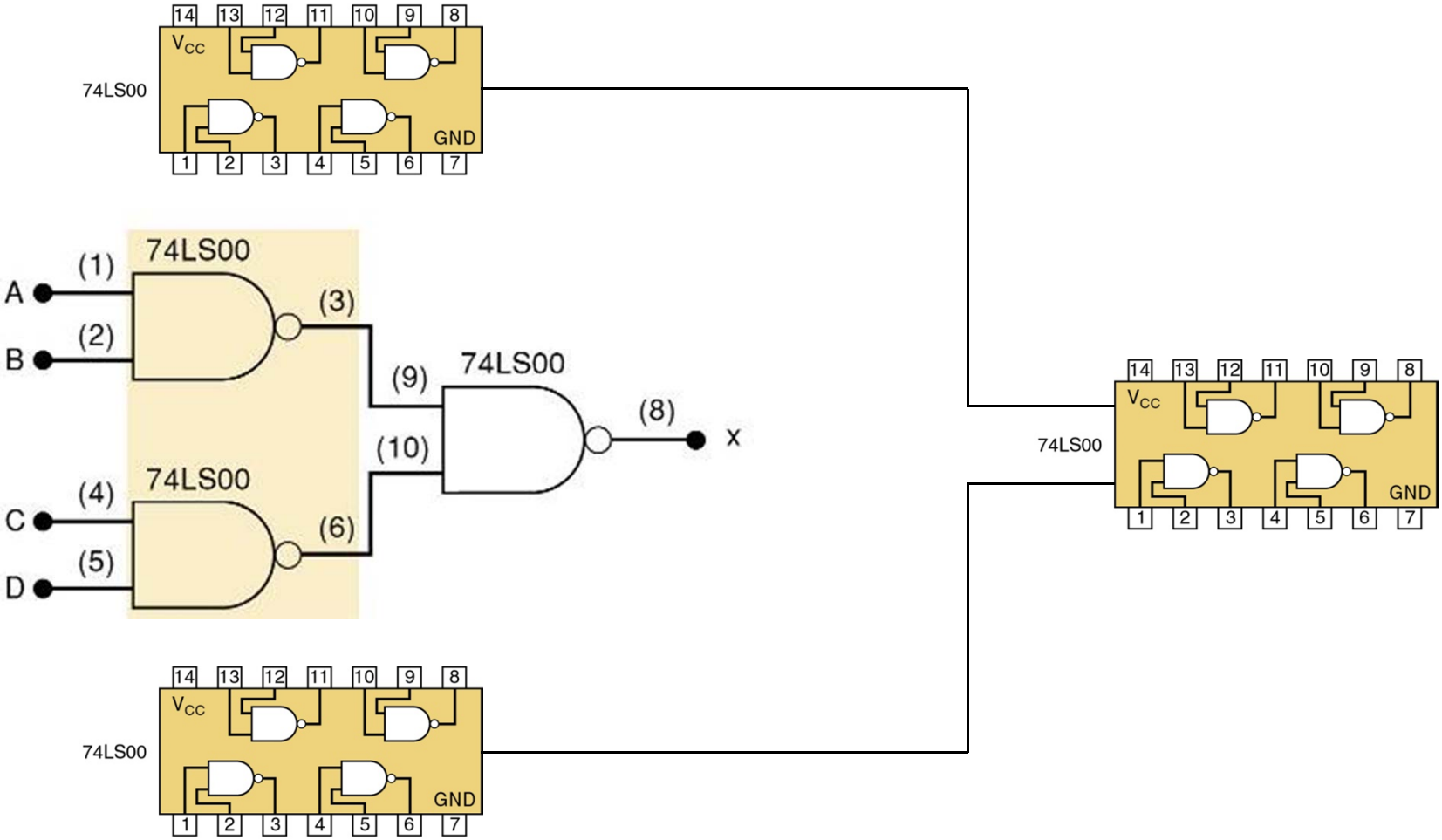

Copyright © 2011, 2007, 2004, 2001, 1998 by Pearson Education, Inc.
Upper Saddle River, New Jersey 07458 • All rights reserved

Alternate Logic-Gate Representations

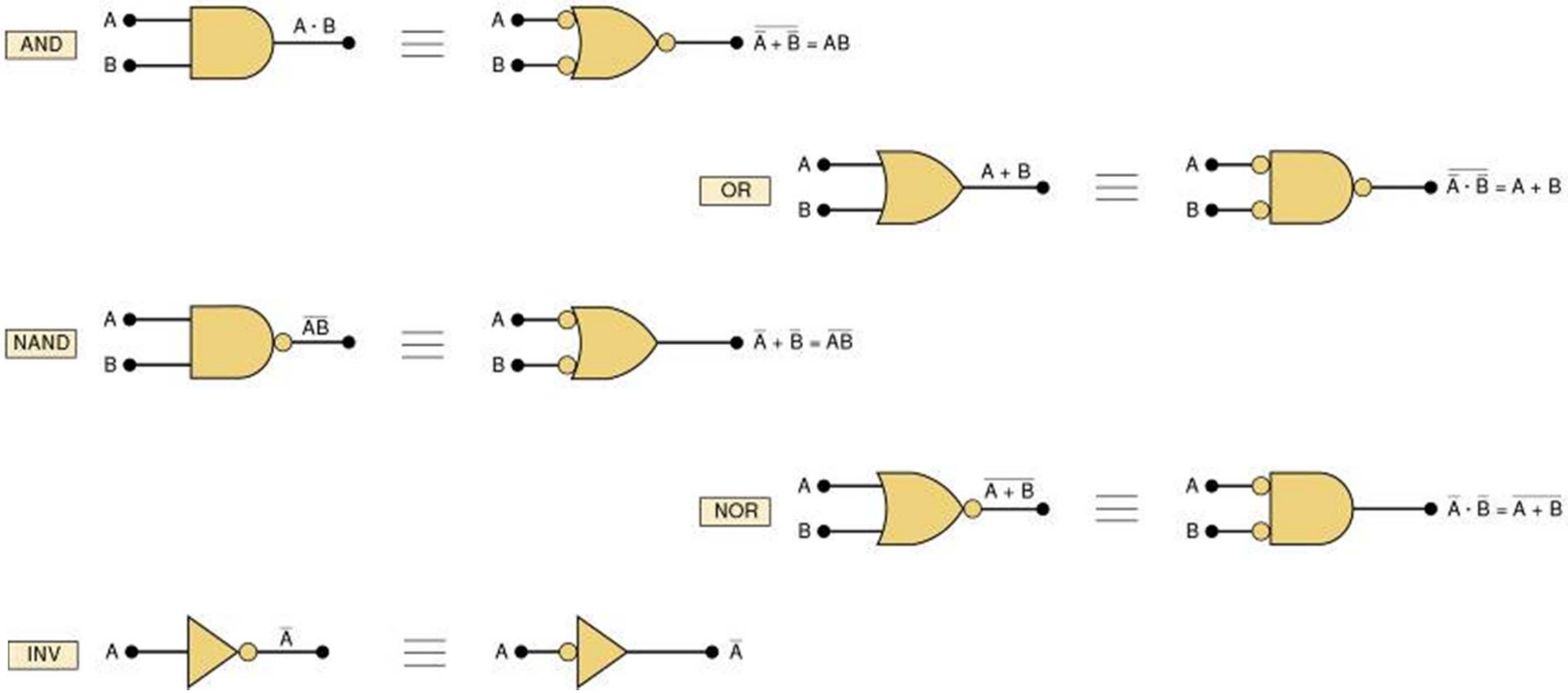

- To convert a standard symbol to an alternate:
  - Invert each input and output in standard symbols.
    - Add an inversion bubble where there are none.
    - Remove bubbles where they exist.

Copyright © 2011, 2007, 2004, 2001, 1998 by Pearson Education, Inc.
Upper Saddle River, New Jersey 07458 • All rights reserved

Alternate Logic-Gate Representations

- Points regarding logic symbol equivalences:
  - The equivalences can be extended to gates with *any* number of inputs.
  - None of the standard symbols have bubbles on their inputs, and all the alternate symbols do.
  - Standard & alternate symbols for each gate represent the same physical circuit.
  - **NAND** and **NOR** gates are inverting gates.
    - Both the standard and the alternate symbols for each will have a bubble on *either* the input or the output.
  - **AND** and **OR** gates are *noninverting* gates.
    - The alternate symbols for each will have bubbles on *both* inputs and output.

Copyright © 2011, 2007, 2004, 2001, 1998 by Pearson Education, Inc.
Upper Saddle River, New Jersey 07458 • All rights reserved

Alternate Logic-Gate Representations

- Active-HIGH – an input/output has *no* inversion bubble.
- Active-LOW – an input or output has an inversion bubble.

Copyright © 2011, 2007, 2004, 2001, 1998 by Pearson Education, Inc.
Upper Saddle River, New Jersey 07458 • All rights reserved

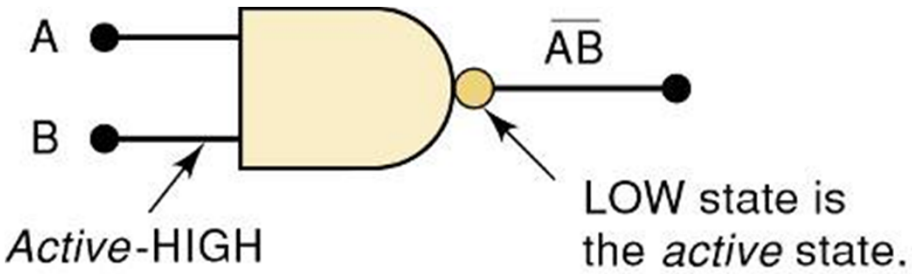

Interpretation of the two **NAND** gate symbols.

Output goes LOW only when *all* inputs are HIGH.

(a)

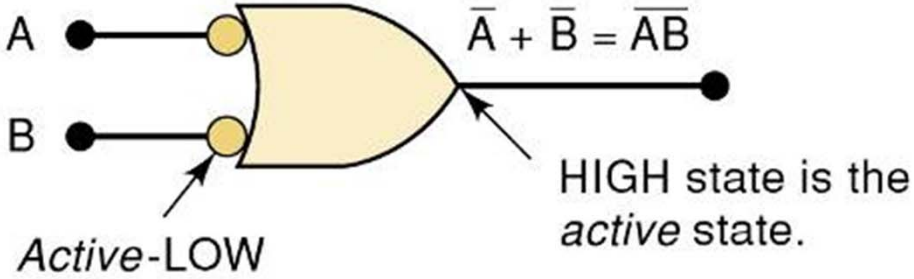

Output is HIGH when *any* input is LOW.

(b)

Copyright © 2011, 2007, 2004, 2001, 1998 by Pearson Education, Inc.
Upper Saddle River, New Jersey 07458 • All rights reserved

Alternate Logic-Gate Representations

Interpretation of the two **OR** gate symbols.

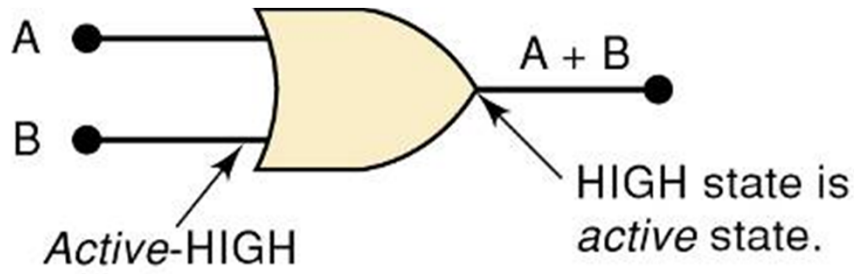

Output goes HIGH when *any* input is HIGH.

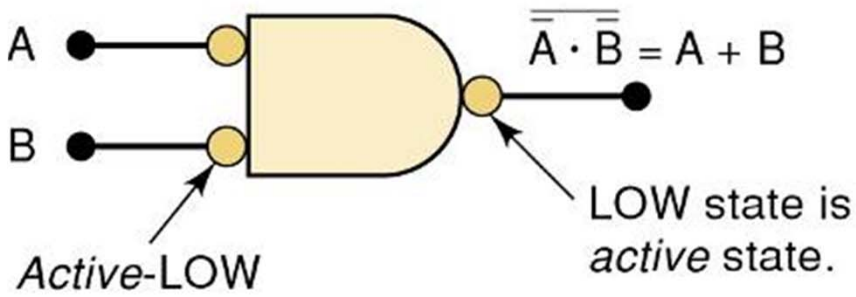

Output goes LOW only when *all* inputs are LOW.

Copyright © 2011, 2007, 2004, 2001, 1998 by Pearson Education, Inc.
Upper Saddle River, New Jersey 07458 • All rights reserved

Which Gate Representation to Use

Proper use of alternate gate symbols in the circuit diagram can make circuit operation much clearer.

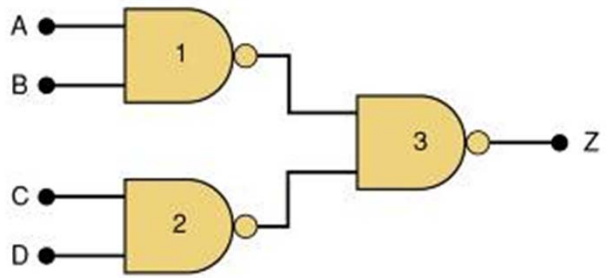

Original circuit using standard **NAND** symbols.

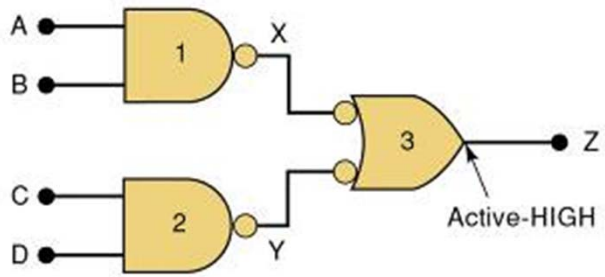

Equivalent representation where output *Z* is active-HIGH.

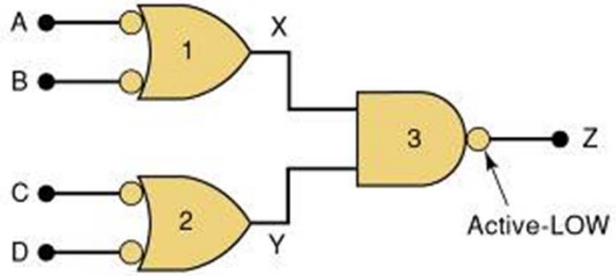

Equivalent representation where output *Z* is active-LOW.

A	B	C	D	Z
0	0	0	0	0
0	0	0	1	0
0	0	1	0	0
0	0	1	1	1
0	1	0	0	0
0	1	0	1	0
0	1	1	0	0
0	1	1	1	1
1	0	0	0	0
1	0	0	1	0
1	0	1	0	0
1	0	1	1	1
1	1	0	0	1
1	1	0	1	1
1	1	1	0	1
1	1	1	1	1

Copyright © 2011, 2007, 2004, 2001, 1998 by Pearson Education, Inc.
Upper Saddle River, New Jersey 07458 • All rights reserved

Which Gate Representation to Use

- When a logic signal is in the *active* state (HIGH or LOW) it is said to be *asserted*.
- When a logic signal is in the *inactive* state (HIGH or LOW) it is said to be *unasserted*.

A bar over a signal means asserted (active) LOW.	$\overline{RD}$	Absence of a bar means asserted (active) HIGH	RD

Copyright © 2011, 2007, 2004, 2001, 1998 by Pearson Education, Inc.
Upper Saddle River, New Jersey 07458 • All rights reserved

Which Gate Representation to Use

- An output signal can have two active states, with an important function in the HIGH state, and another in the LOW state.
  - It is customary to label such signals so both active states are apparent.

A common example is the read/write signal.

$$RD/\overline{WR}$$

When this signal is HIGH, the read operation *(RD)* is performed; when it is LOW, the write operation ($\overline{WR}$) is performed.

Copyright © 2011, 2007, 2004, 2001, 1998 by Pearson Education, Inc.
Upper Saddle River, New Jersey 07458 • All rights reserved

Which Gate Representation to Use

- When possible, choose gate symbols so bubble outputs are connected to bubble input.
  - Nonbubble outputs connected to nonbubble inputs.

Copyright © 2011, 2007, 2004, 2001, 1998 by Pearson Education, Inc.
Upper Saddle River, New Jersey 07458 • All rights reserved

Which Gate Representation to Use

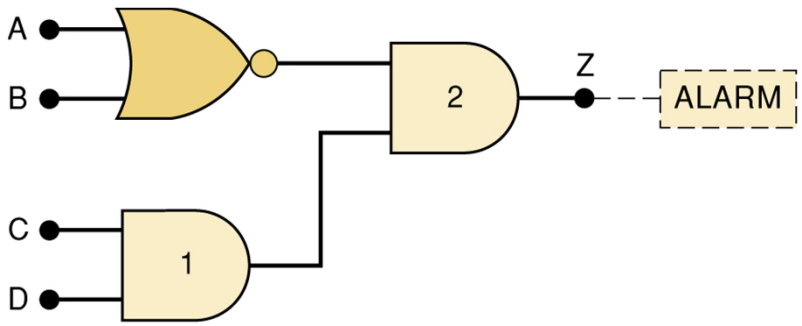

The logic circuit shown activates an alarm when output *Z* goes HIGH.

Modify the circuit diagram so it represents the circuit operation more effectively.

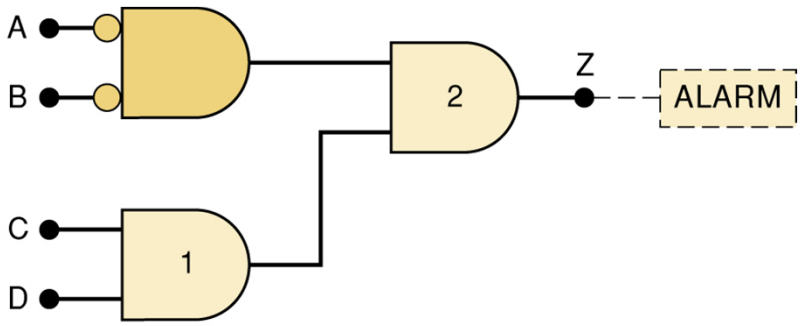

The NOR gate symbol should be changed to the alternate symbol with a nonbubble (active-HIGH) output to match the nonbubble input of AND gate 2.

The circuit now has nonbubble outputs connected to nonbubble inputs of gate 2.

Copyright © 2011, 2007, 2004, 2001, 1998 by Pearson Education, Inc.
Upper Saddle River, New Jersey 07458 • All rights reserved